Tuesday 14th April
WALT: Identify Angles

A right angle is _____ degrees.
Acute angles are _____ than a right angle.
Obtuse angles are _____ than a right angle.

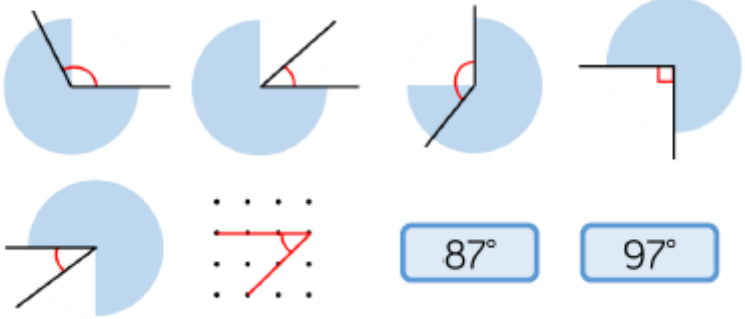

Sort the angles into acute, obtuse and right angles.

87° 97°

Label the angles. O for obtuse, A for acute and R for right angle.

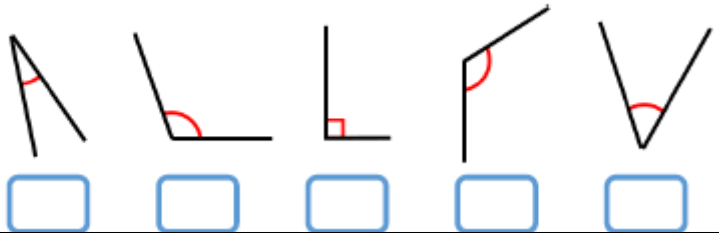

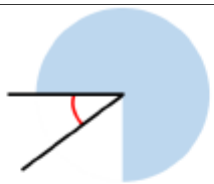

I know the angle is not obtuse.

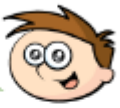

Teddy

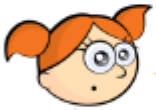

Alex

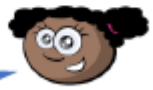

I know the angle is acute.

I think the angle is roughly 45°.

Whitney

Who is correct?
Explain your reasons.

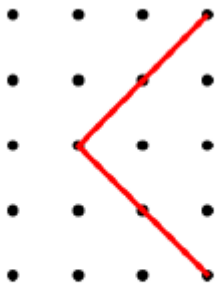

Is the angle acute, obtuse or a right angle?
Can you explain why?

Find the sum of the largest acute angle and the smallest obtuse angle in this list:

12° 98° 87° 179° 90° 5°